The Gingerbread Man Subtraction within 20

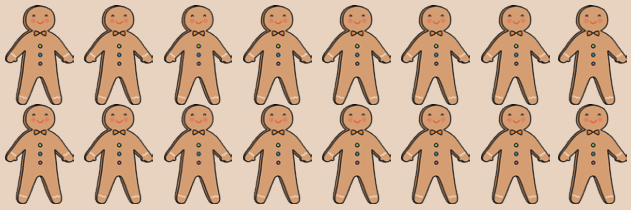

Write down the answers in the circles.

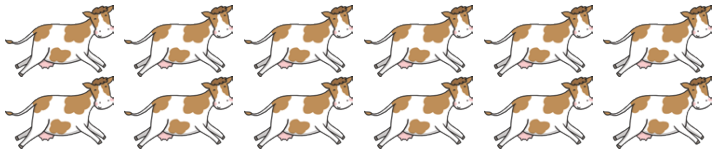

- 5 =

0 1 2 3 4 5 6 7 8 9 10 11 12 13 14 15 16 17 18 19 20

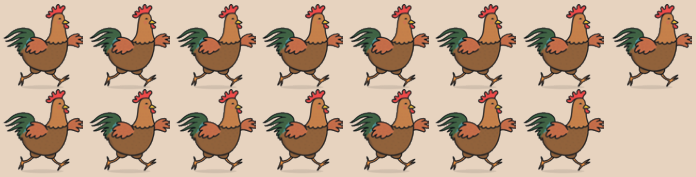

- 6 =

0 1 2 3 4 5 6 7 8 9 10 11 12 13 14 15 16 17 18 19 20

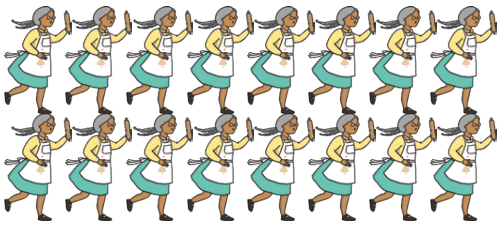

- 8 =

0 1 2 3 4 5 6 7 8 9 10 11 12 13 14 15 16 17 18 19 20

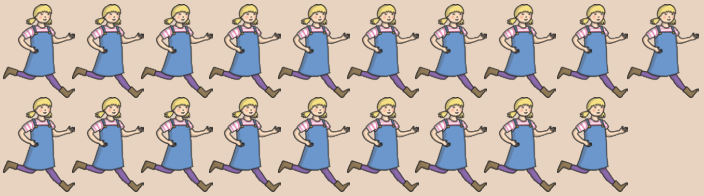

- 11 =

0 1 2 3 4 5 6 7 8 9 10 11 12 13 14 15 16 17 18 19 20

- 18 =

0 1 2 3 4 5 6 7 8 9 10 11 12 13 14 15 16 17 18 19 20

The Gingerbread Man Subtraction within 20 **Answers**

Write down the answers in the circles.

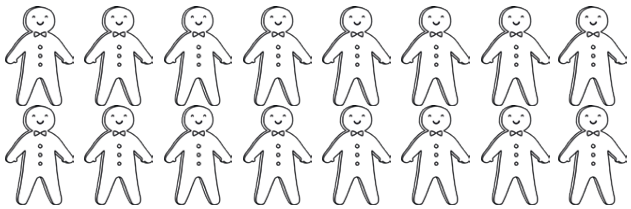

- 5 = 11

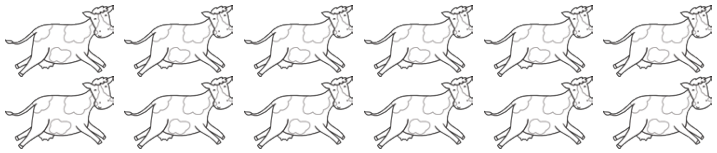

- 6 = 6

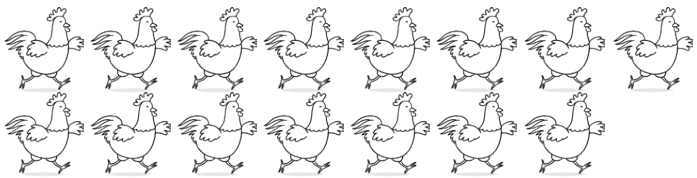

- 8 = 7

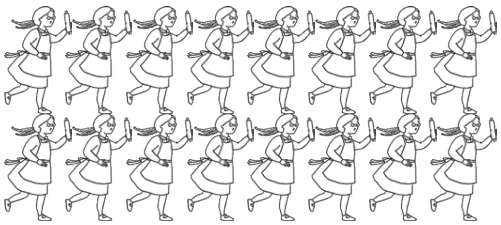

- 11 = 5

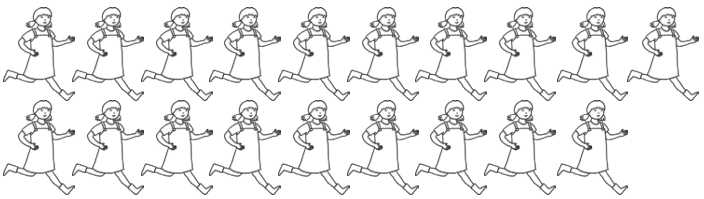

- 18 = 1

The Gingerbread Man Subtraction within 20

Write down the answers in the circles.

13 - 4 =

0 1 2 3 4 5 6 7 8 9 10 11 12 13 14 15 16 17 18 19 20

18 - 6 =

0 1 2 3 4 5 6 7 8 9 10 11 12 13 14 15 16 17 18 19 20

17 - 11 =

0 1 2 3 4 5 6 7 8 9 10 11 12 13 14 15 16 17 18 19 20

19 - 14 =

0 1 2 3 4 5 6 7 8 9 10 11 12 13 14 15 16 17 18 19 20

20 - 7 =

0 1 2 3 4 5 6 7 8 9 10 11 12 13 14 15 16 17 18 19 20