1

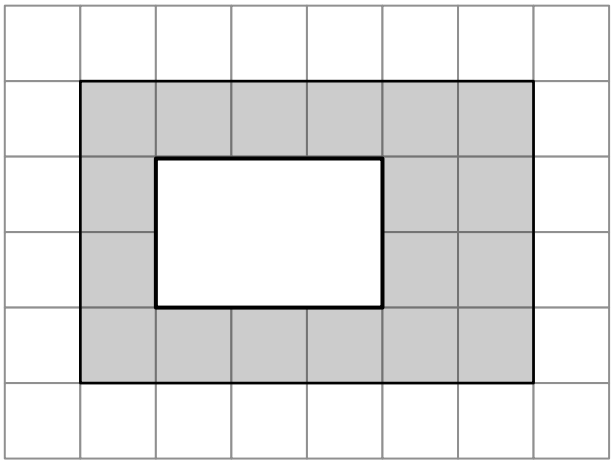

[2018]

Here is a 1 cm square grid. Some of the grid is shaded.

What is the area of the shaded shape?

cm²

[1 mark]

2

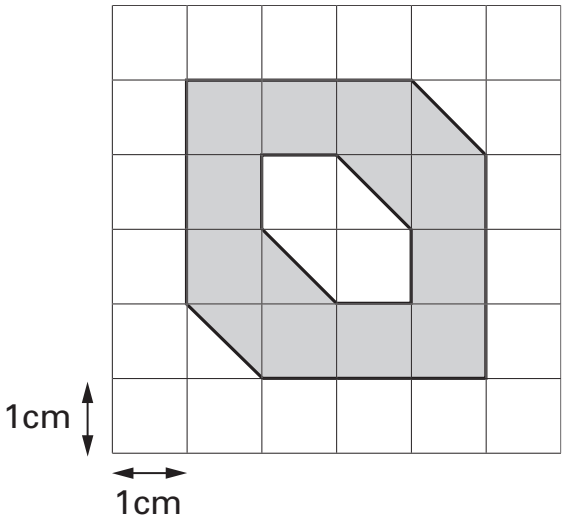

[2005]

Here is a 1cm square grid. Some of the grid is shaded.

What is the area of the shaded shape?

cm²

[1 mark]

Contains public sector information licensed under the Open Government Licence v3.0
www.nationalarchives.gov.uk/doc/open-government-licence

3

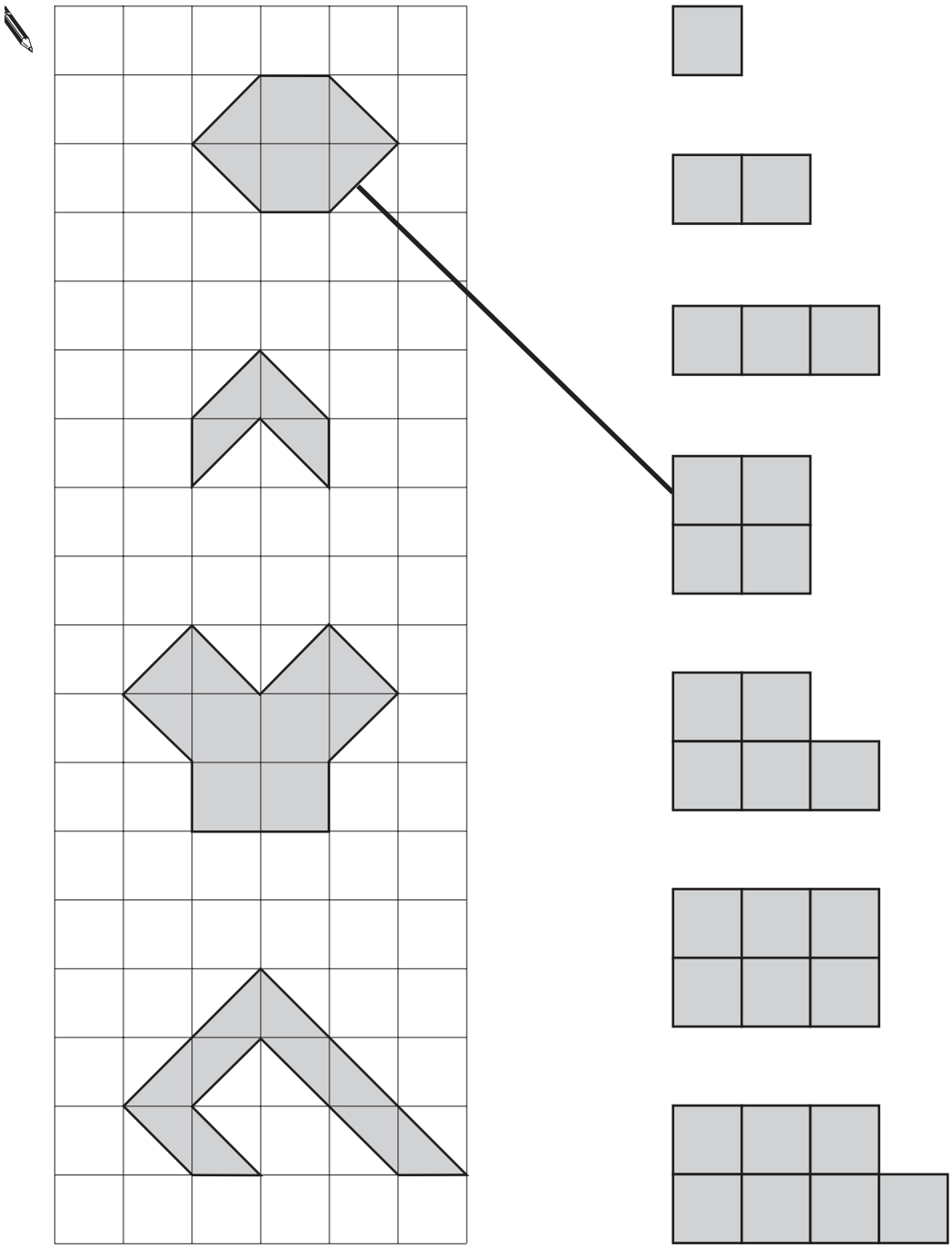

[2002]

Match each shape on the left to one with **equal area** on the right.

One has been done for you.

[2 marks]

4

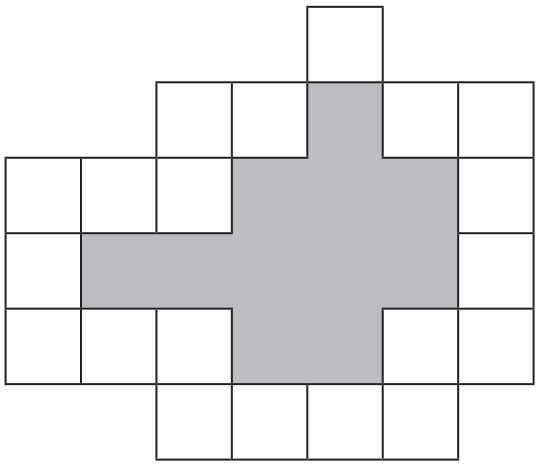

Here is a set of 20 squares around a shaded space.

[2013]

What is the area of the shaded space?

squares

[1 mark]

5

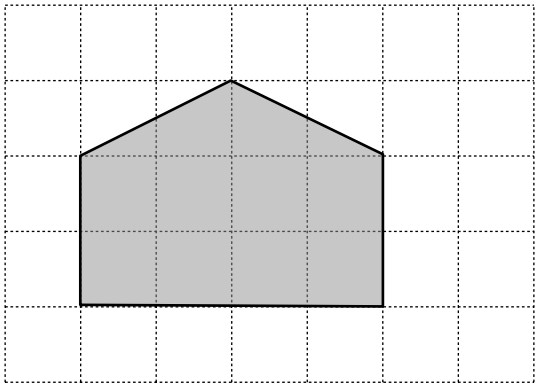

Here is a shaded shape on a 1 cm square grid.

[2012]

What is the area of the shaded shape?

cm^2

[1 mark]

6

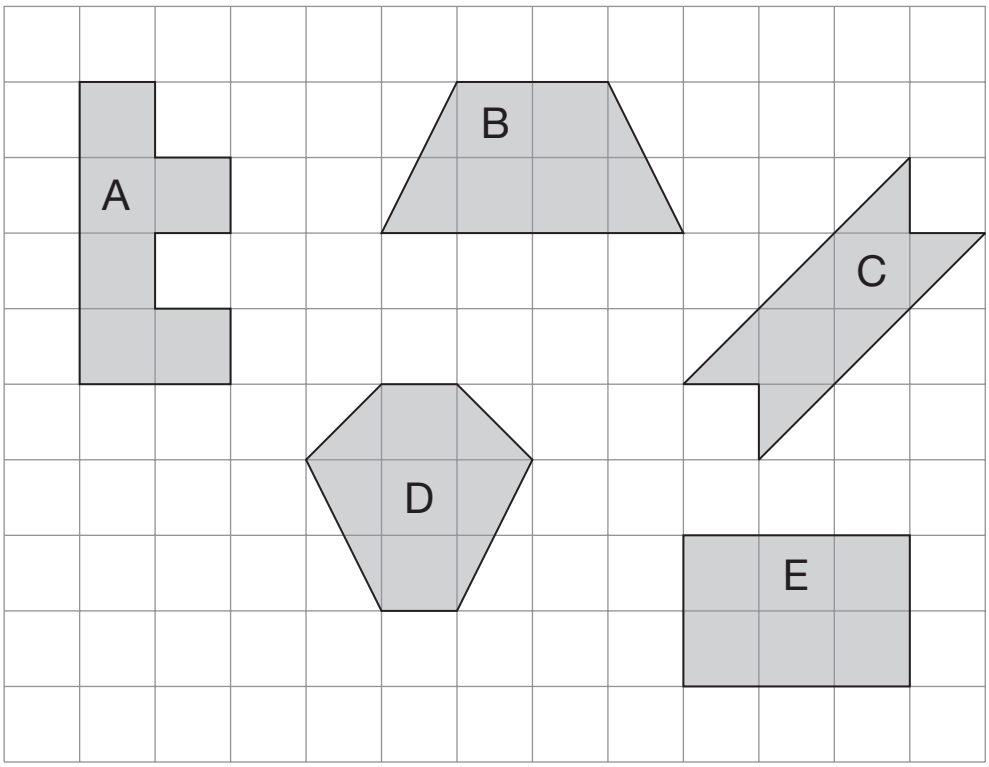

Here are some shapes on a 1 cm square grid.

[2011]

What is the **perimeter** of shape A?

cm

Write the letter of the shape that has the **smallest area**.

[2 marks]

7

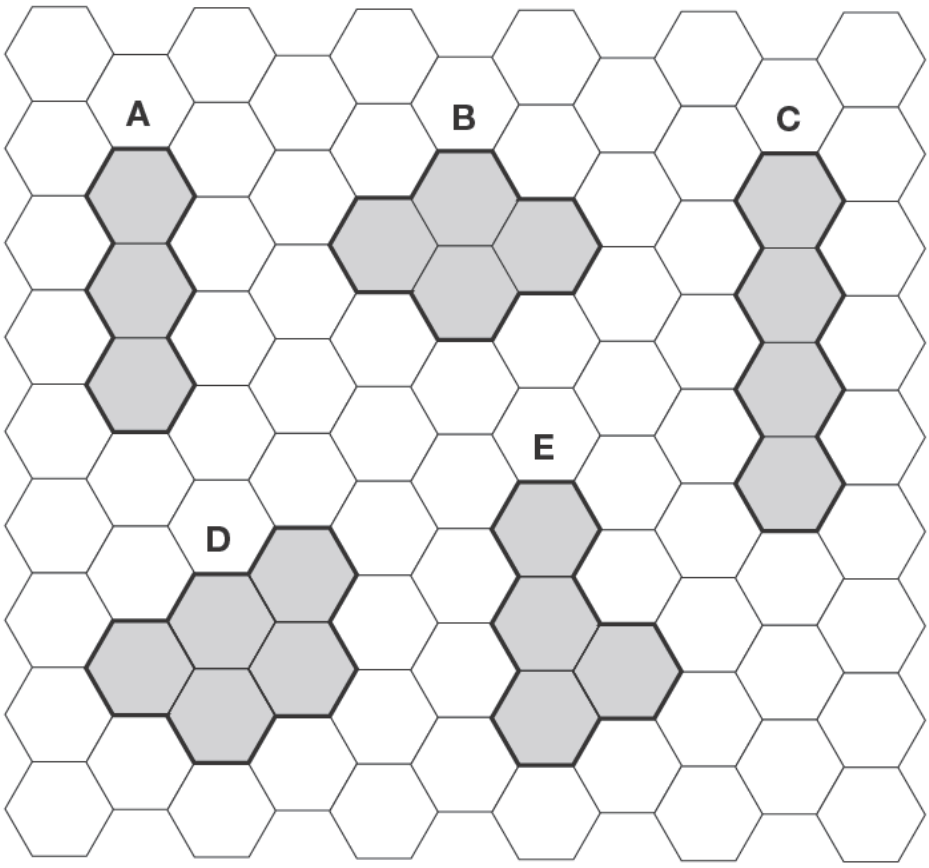

Here are five shapes on a regular grid.

[2012]

Which shape has the longest perimeter?

[2 marks]

8

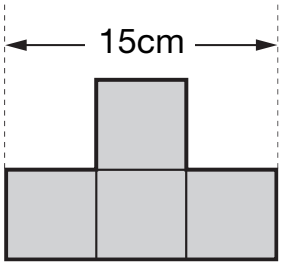

This shape is made from 4 shaded squares.

[2006]

Not actual size

Calculate the perimeter of the shape.

[1 mark]

9

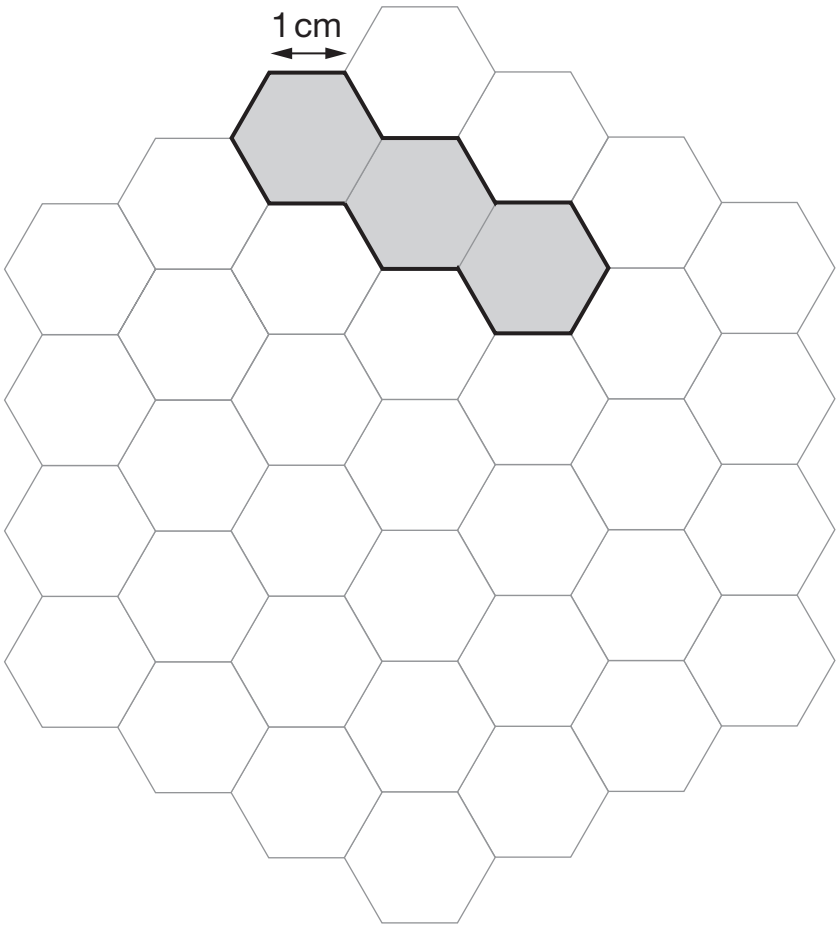

[2007]

Here is a grid of regular hexagons.

The shaded shape has an area of 3 hexagons and a perimeter of 14 cm.

Draw another shape on the grid which has an **area** of 4 hexagons and a **perimeter** of 14 cm.

[1 mark]

10

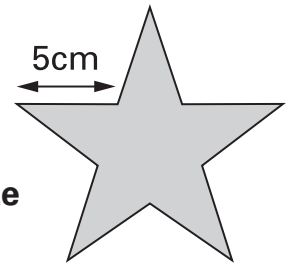

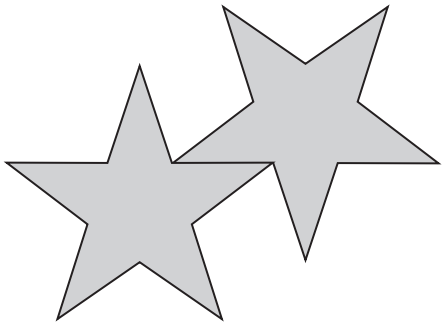

[2004]

Millie has some star-shaped tiles.

Each edge of a tile is 5 centimetres long.

Not actual size

She puts two tiles together to make this shape.

Work out the perimeter of Millie's shape.

cm

[1 mark]

11

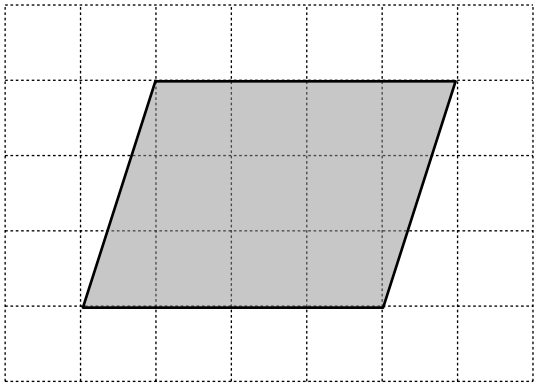

[Extra]

Here is a parallelogram on a 1 cm square grid.

What is the area of the parallelogram?

cm^2

[1 mark]

12

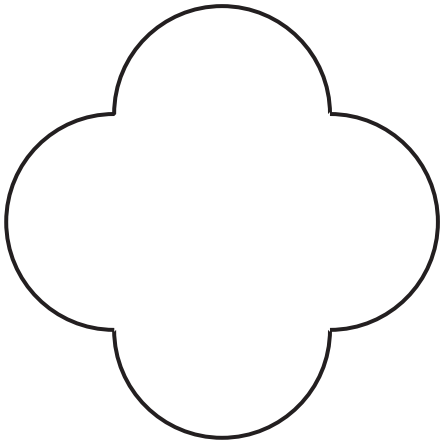

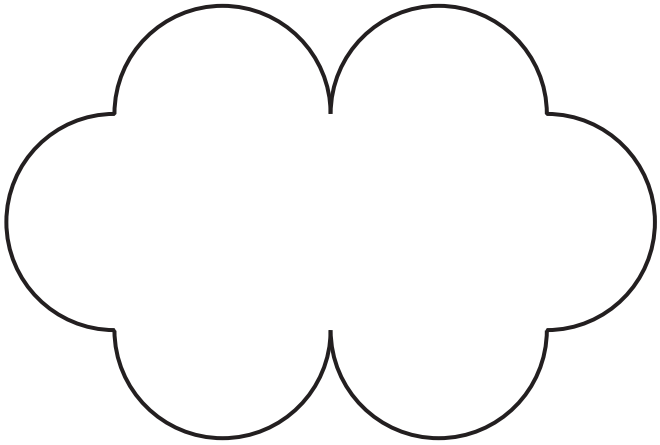

This shape is made out of four identical curves.

[2014]

Not actual size

The perimeter of the shape is 28 centimetres.

A new shape is made out of curves of the same size.

What is the perimeter of the new shape?

Show your method

[2 marks]

13 [2000]

Liam has two rectangular tiles like this.

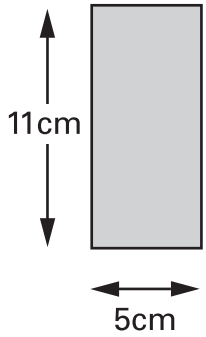

He makes this L shape.

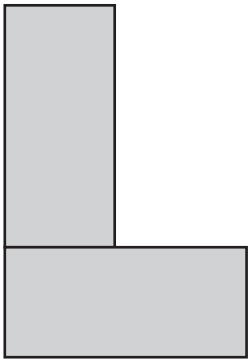

What is the perimeter of Liam's L shape?

cm

[1 mark]

14 [2016S]

The area of a rugby pitch is 6,108 square metres.

A football pitch measures 112 metres long and 82 metres wide.

How much larger is the area of the football pitch than the area of the rugby pitch?

Show your method

[2 marks]

15

[2009]

Lara has some identical rectangles.

They are 7 centimetres long and 2 centimetres wide.

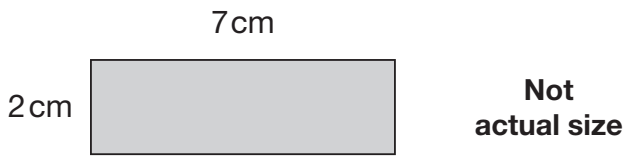

She uses **five** of her rectangles to make the large rectangle below.

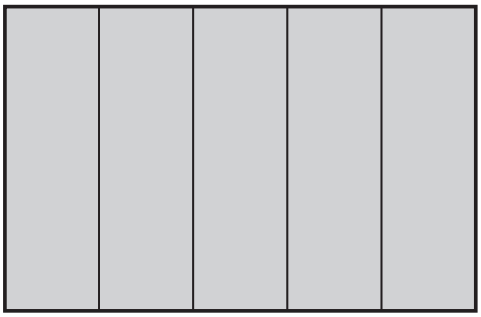

What is the **perimeter** of the large rectangle?

cm

What is the **area** of the large rectangle?

cm^2

[2 marks]

16

[2001]

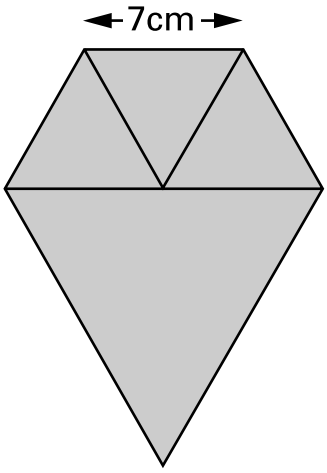

Lauren has **three small equilateral triangles** and **one large equilateral triangle**.

The small triangles have sides of **7 centimetres**.

Lauren makes this shape.

Not actual size

Calculate the **perimeter** of the shape.

Do **not** use a ruler.

cm

[2 marks]

17

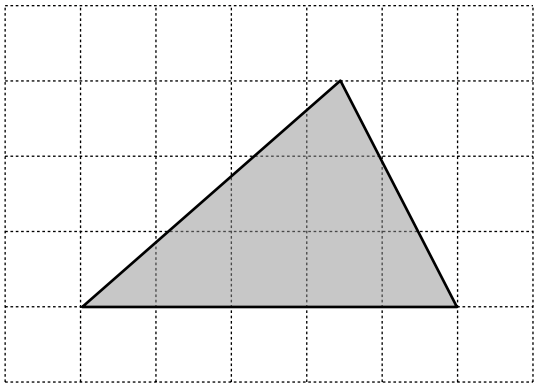

[Extra]

Here is a triangle on a 1 cm square grid.

What is the area of the triangle?

cm^2

[1 mark]

18

[2017]

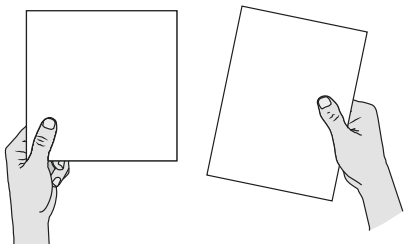

A square tile measures 20cm by 20cm.

A rectangular tile is 3cm **longer** and 2cm **narrower** than the square tile.

What is the **difference in area** between the two tiles?

Show your method

[3 marks]

19

[2010]

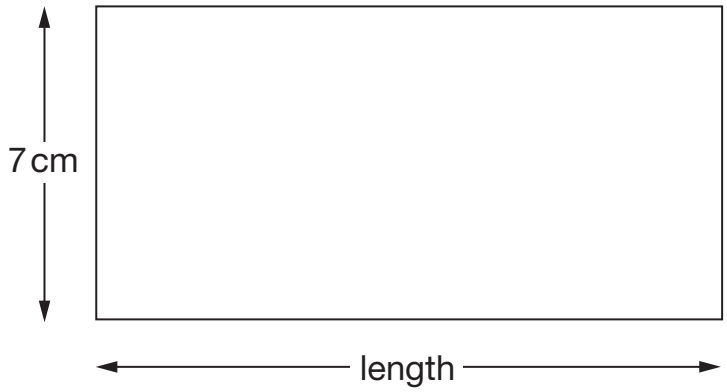

Not actual size

The perimeter of this rectangle is 50 centimetres.

Calculate the length of the rectangle.

Show your method

[2 marks]

20

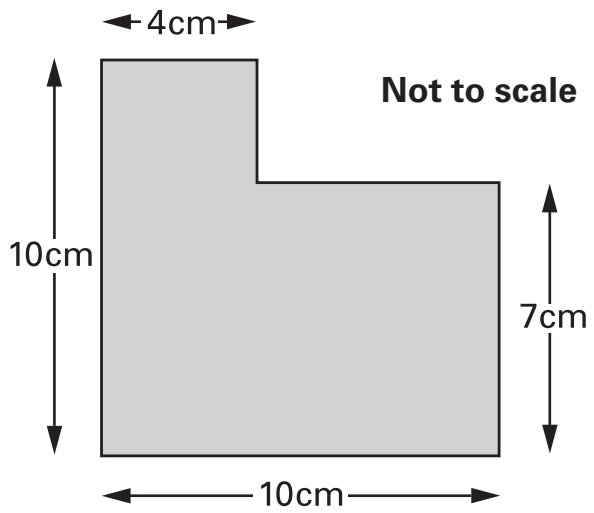

What is the area of this shape?

[2002]

Show your method

[2 marks]

21

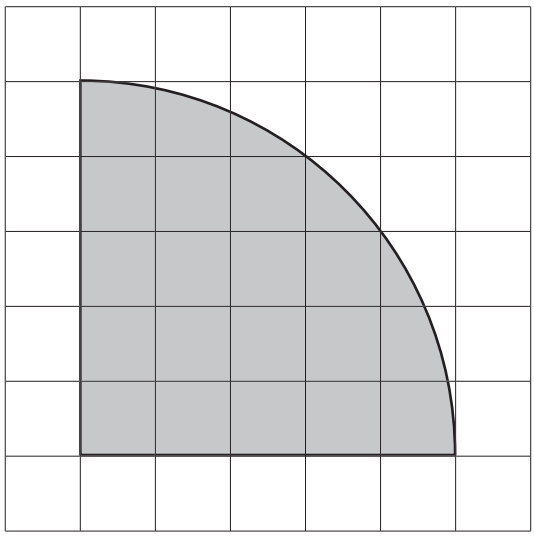

This shape is drawn on a centimetre square grid.

[Extra]

Estimate the **area** of the shape.

cm^2

[1 mark]

22

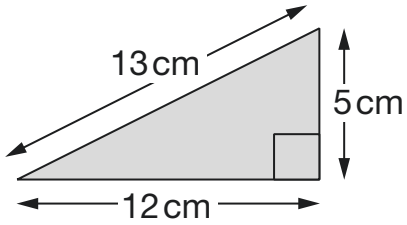

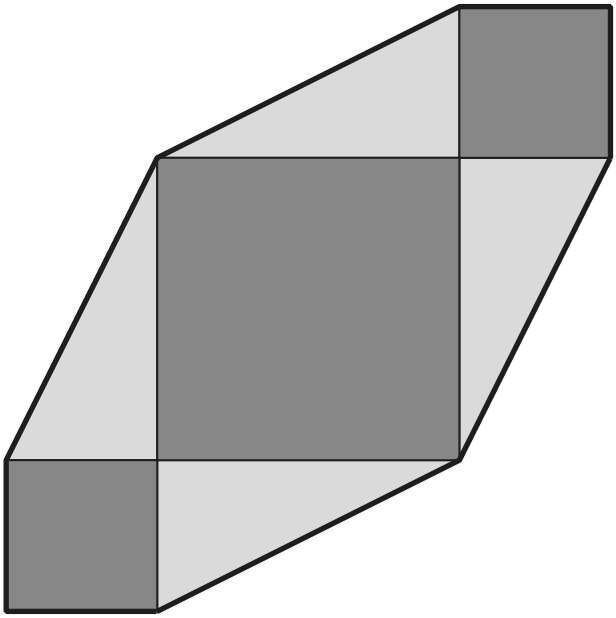

Chen has some right-angled triangular tiles.

[2015]

Not actual size

He makes this shape with four of his triangular tiles and three square tiles.

Not actual size

What is the **perimeter** of Chen's shape?

Show your method

[2 marks]

23

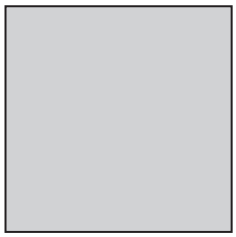

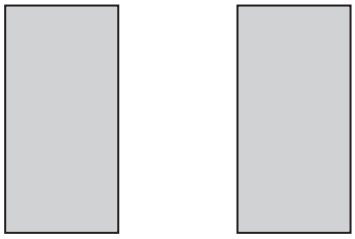

[2008]

The perimeter of a square is 72 centimetres.

Not actual size

The square is cut in half to make two identical rectangles.

What is the perimeter of one rectangle?

Show your method

[2 marks]

24 [Extra]

The perimeter of a rectangle is one metre.

Each longer side is 36 centimetres.

What is the length of each shorter side?

Show your method

[2 marks]

25

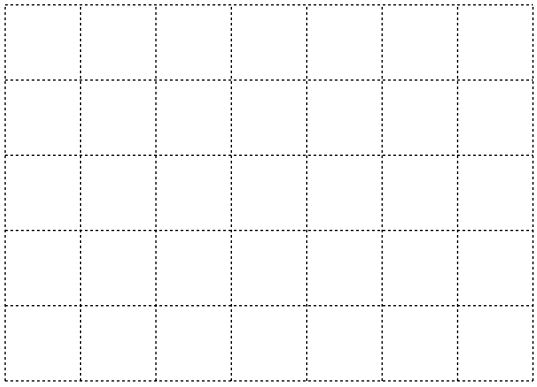

[Extra]

On the centimetre square grid below, draw a parallelogram that has an area of 8 cm^2

[1 mark]

26

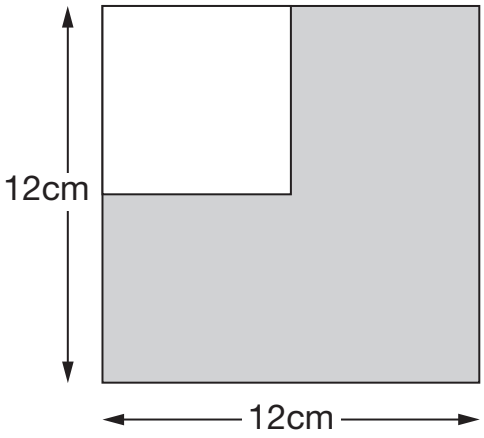

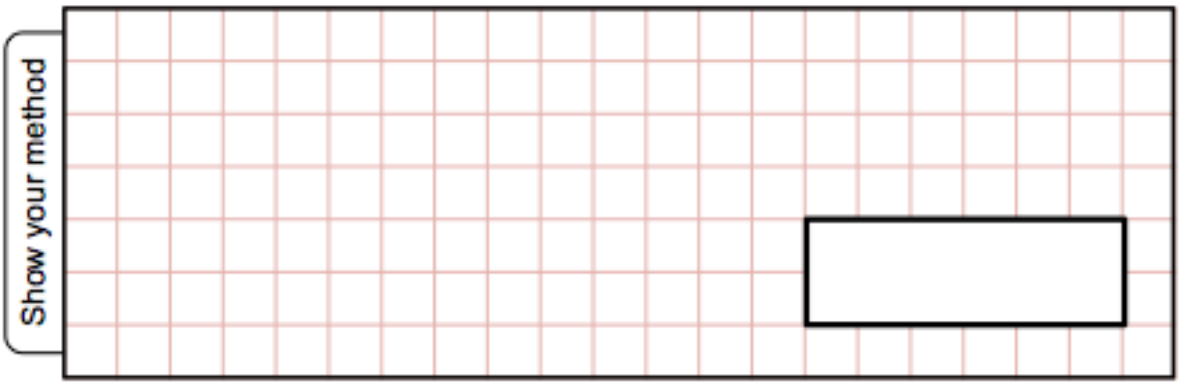

[2007]

A white square is painted in one corner of a grey square.

Each side of the white square is half the length of a side of the grey square.

Not actual size

What is the area of the grey section?

Show your method

[2 marks]

27

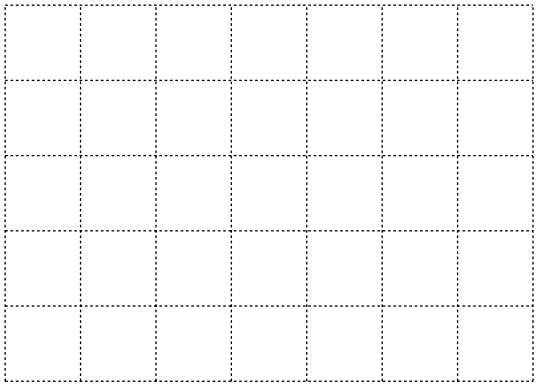

[Extra]

On the centimetre square grid below, draw a triangle that has an area of 5 cm^2

[1 mark]

28

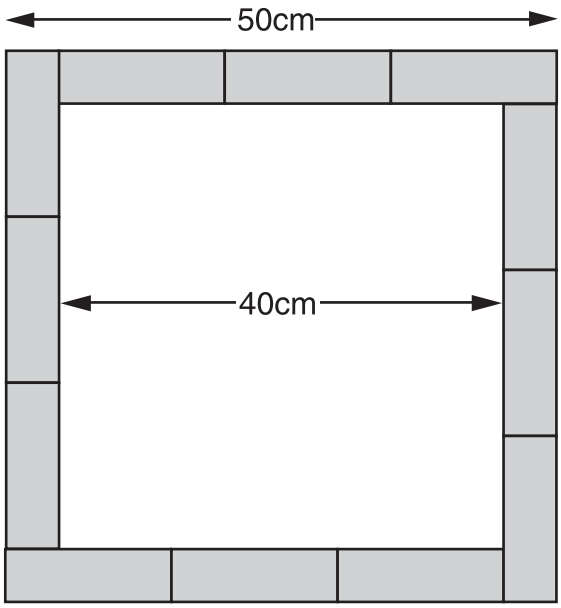

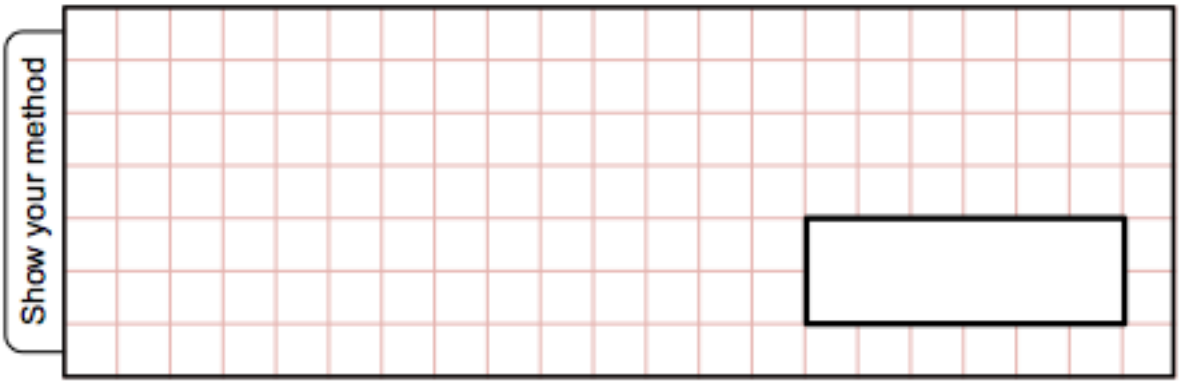

[2000]

Twelve rectangles, all the same size, are arranged to make a square, as shown in the diagram.

Calculate the area of one of the rectangles.

Show your method

[2 marks]

29

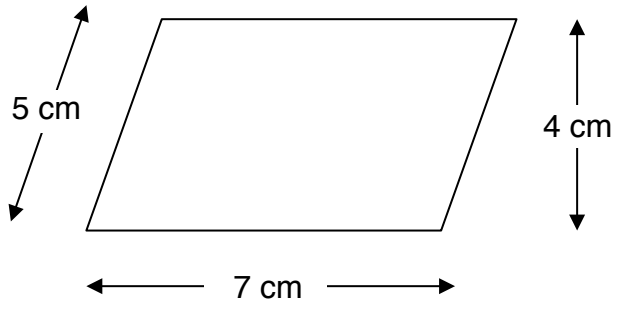

Calculate the area of the parallelogram?

[Extra]

cm²

[1 mark]

30

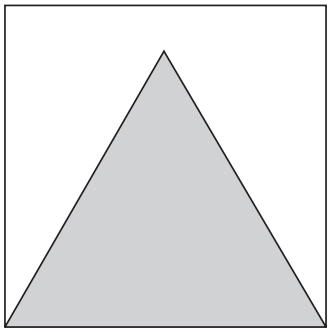

Here is an equilateral triangle inside a square.

[2004]

Not actual size

The perimeter of the triangle is 48 centimetres.

Calculate the perimeter of the **square**?

Show your method

[2 marks]

31

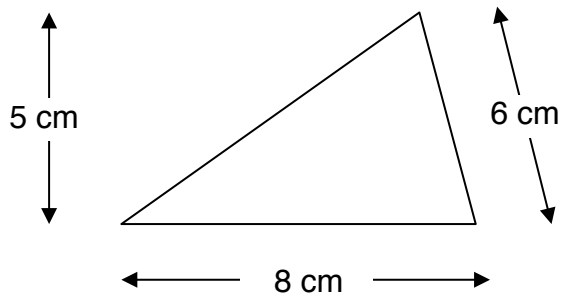

Calculate the area of the triangle?

[Extra]

cm²

[1 mark]

32

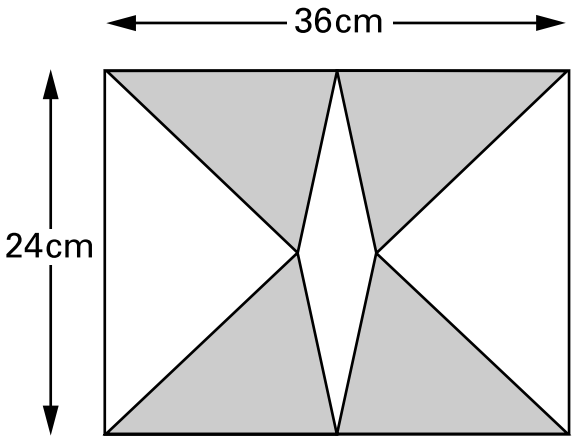

The diagram shows **4 identical shaded triangles** in a rectangle.

[2001]

Not actual size

The rectangle measures **36 centimetres by 24 centimetres**.

Calculate the **area** of **one shaded triangle**.

Show your method

[2 marks]

33

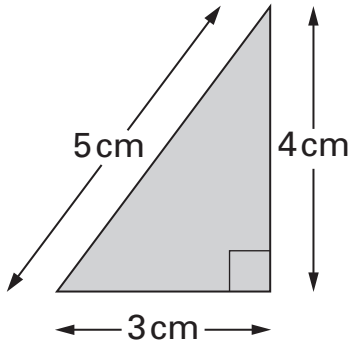

[Extra]

Jody has some triangular tiles like this:

I use two of these tiles to make different shapes.

For each shape, work out its perimeter.

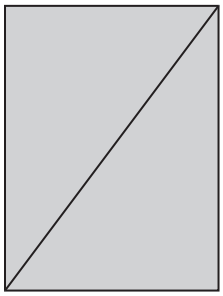

The perimeter of the rectangle is:

cm

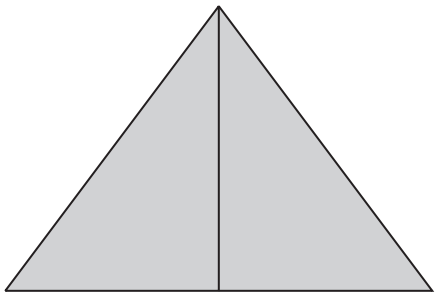

The perimeter of the isosceles triangle is:

cm

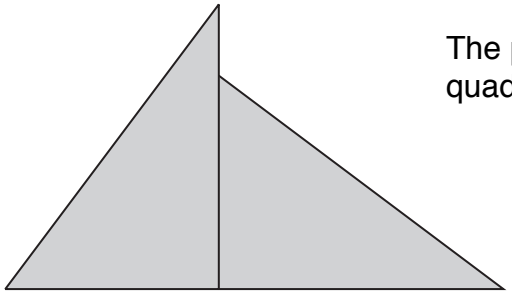

The perimeter of the quadrilateral is:

cm

[3 marks]